YayMath.org

Trigonometry – Graphing SIN and COS

The video covers the following exercises. Print this sheet and work with the group!

Unit Circle overview:

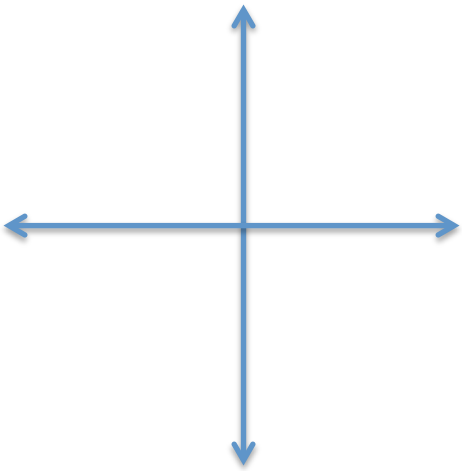

y = sin x

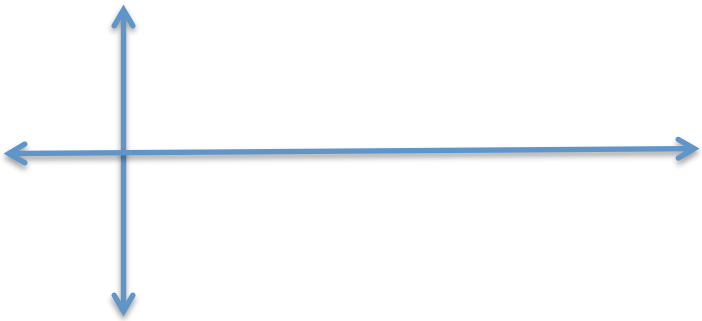

x	y

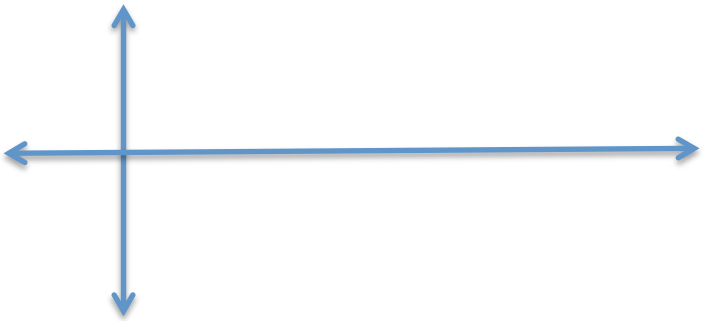

y = cos x

x	y