ROOFS

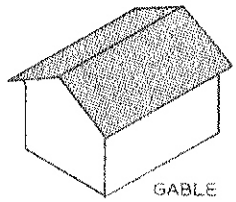
GABLE

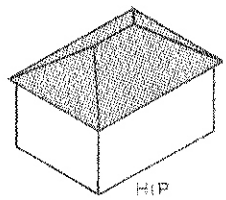
HIP

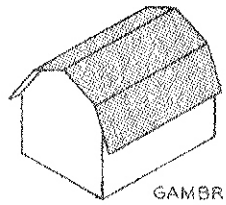
GAMBREL

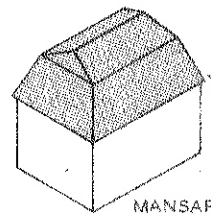
MANSARD

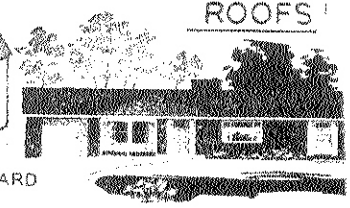

1

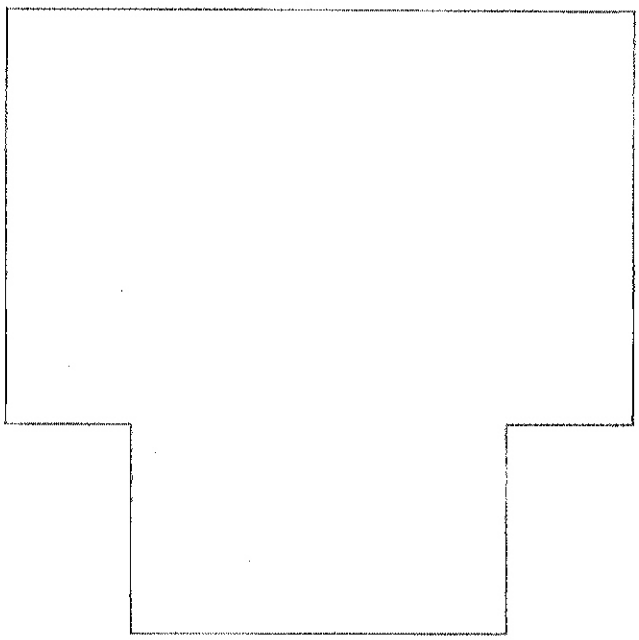

COMPLETE THE TOP VIEW OF THE ROOF WITH TWO INTERSECTING GABLE ROOFS WITH EQUAL PITCHES.

2

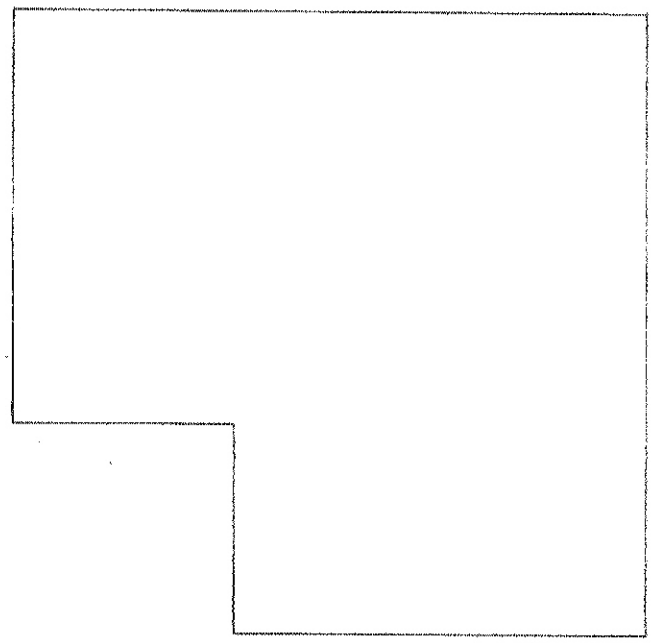

COMPLETE THE TOP VIEW OF THE HIPPED ROOF WITH EQUAL PITCHES.

3

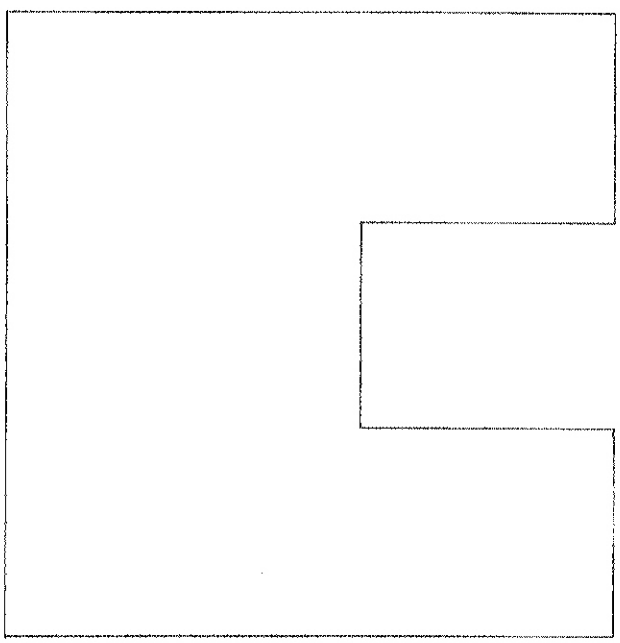

COMPLETE THE TOP VIEW OF THE GABLE ROOF WITH EQUAL PITCHES.

4

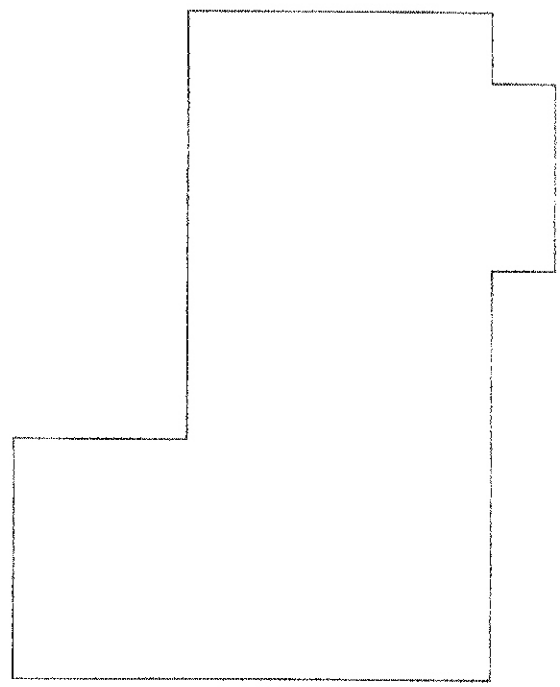

COMPLETE THE TOP VIEW OF THE HIPPED ROOF WITH EQUAL PITCHES.

Architectural Drafting © James H. Earle	NAME FILE NO. SEC. DATE	minutes	grade	37